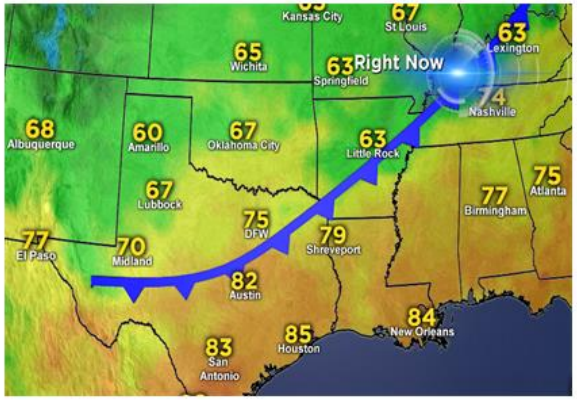

**What can you predict will happen to the weather in Austin tomorrow?**

- It will be warmer
- It will be colder

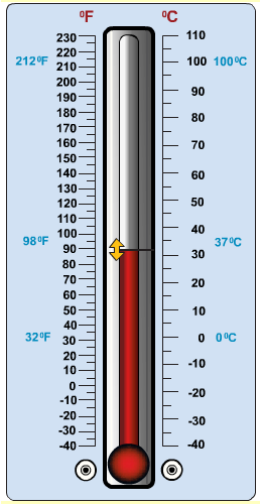

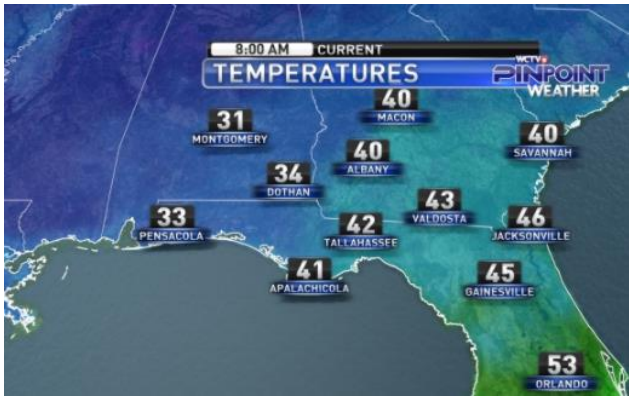

What city does the thermometer represent?

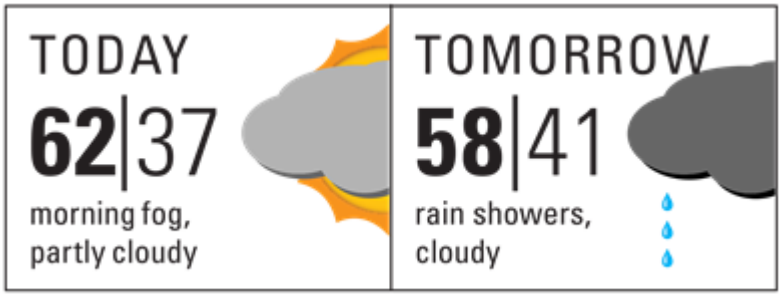

What weather symbol would you expect to be on the map for this kind of weather?

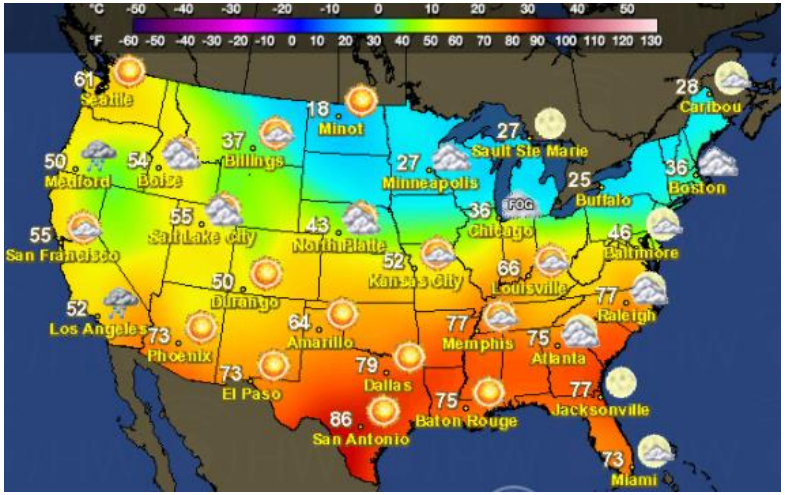

In what city would it be most appropriate to wear shorts and a t-shirt?

Copyright Accelerating Success 2018

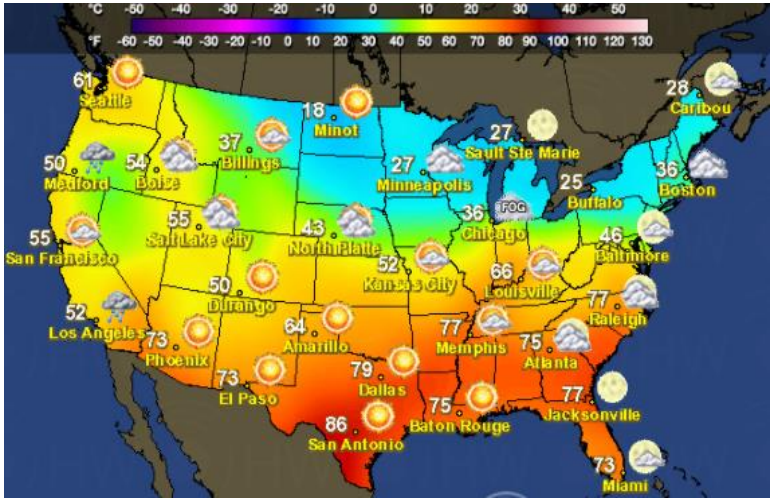

Where would it be most appropriate to wear a big coat today?

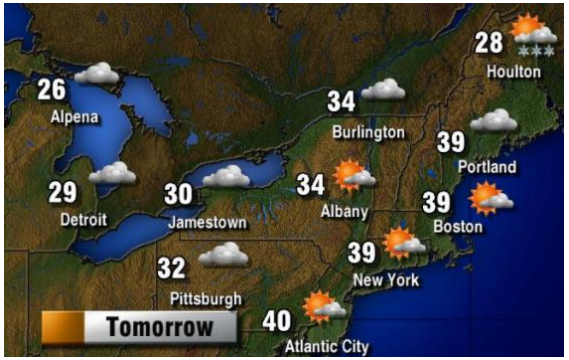

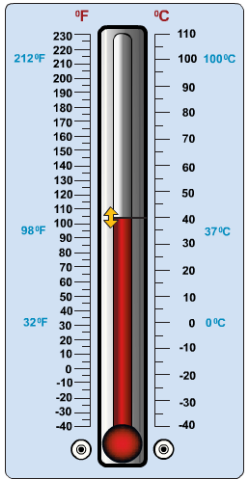

What city does the thermometer represent?

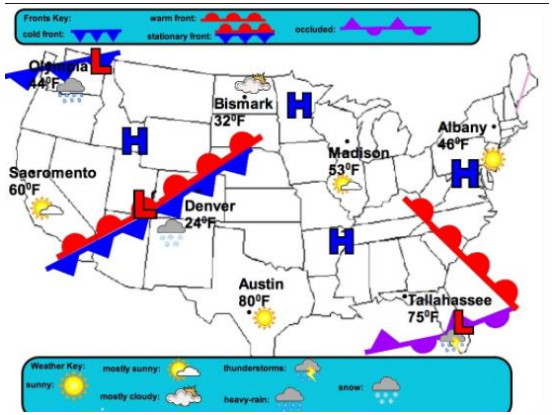

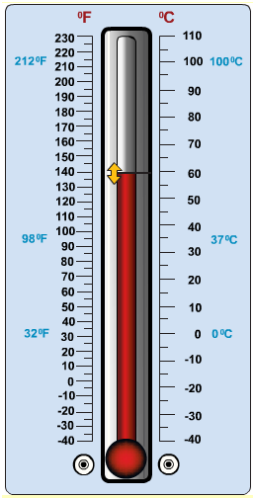

What city does the thermometer represent?

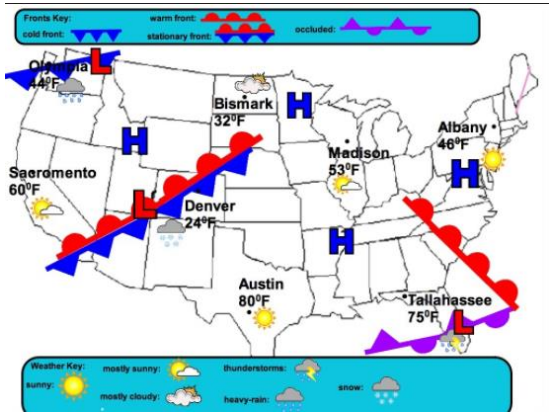

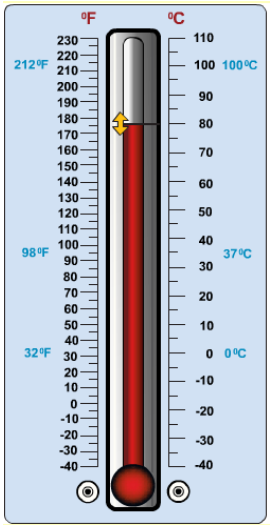

What city does the thermometer represent?

Copyright Accelerating Success 2018

**Why is it cooler in Lubbock than Houston?**

- A warm front just passed through
- A cold front just passed through

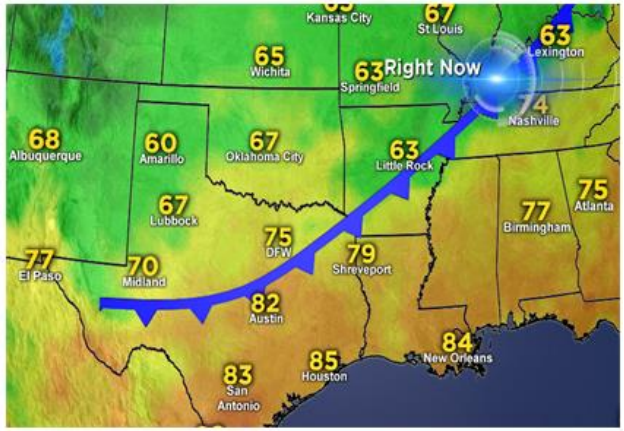


**What type of data does this map show?**

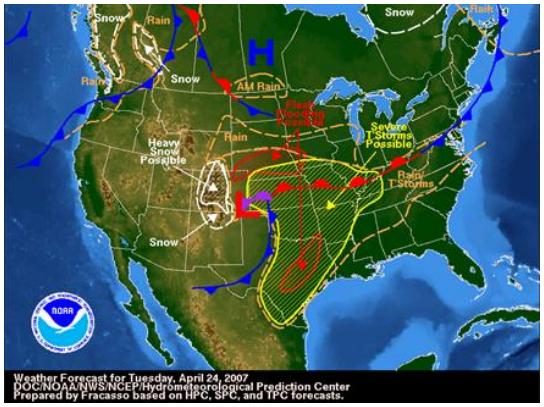


Weather or Climate

First, study the flash cards that have the weather symbol and the meaning. You can quiz the members of your group. Work together!

After you have mastered the list, you can play memory with the second set of cards that have the weather symbol and the meaning on separate cards.

Copyright Accelerating Success 2018

| | |
|---|---|
| Rainy 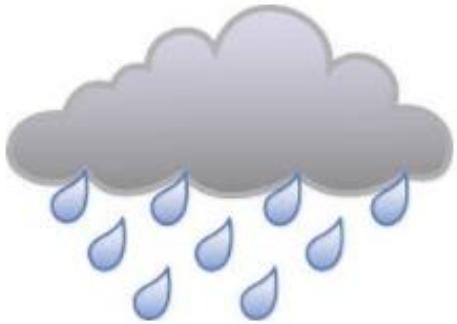 | Thunder storm 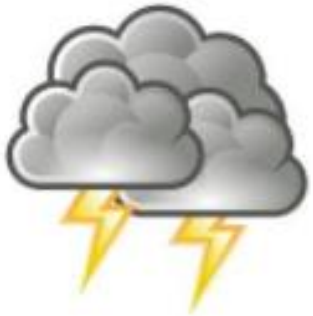 |
| Cloudy 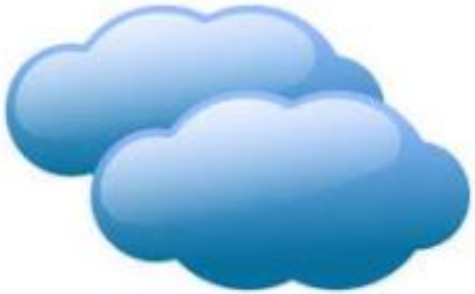 | Snow 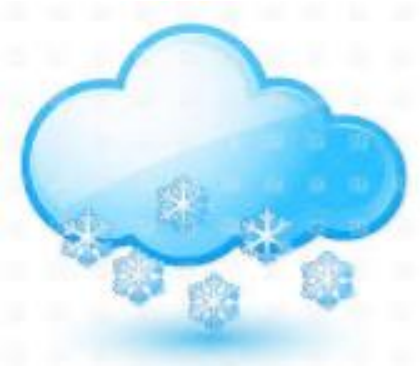 |

Copyright Accelerating Success 2018

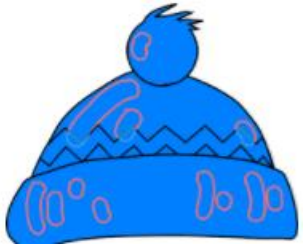

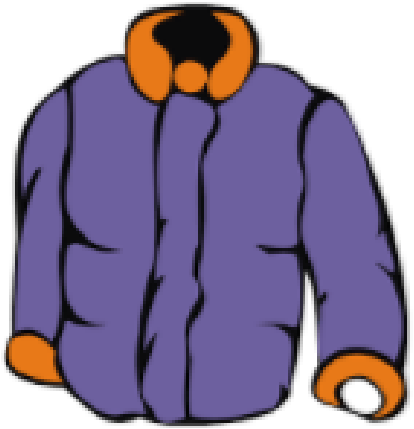

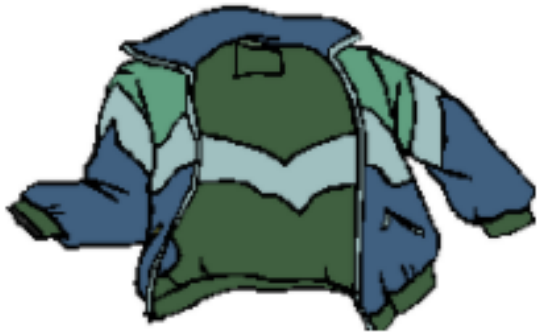

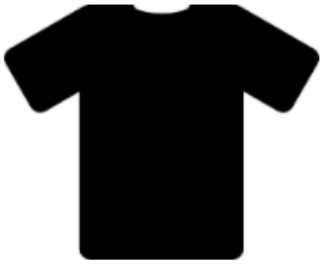

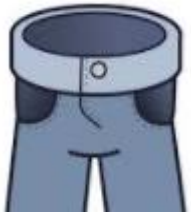

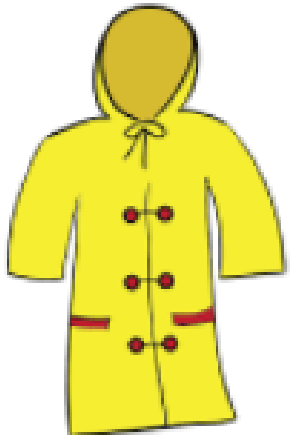

| | |
|---|---|
| Place a weather symbol in the square below. Then find the appropriate clothing that you would predict a child would wear if they saw those symbols. | Place the clothing below that you think matches the weather symbol. |

Copyright Accelerating Success 2018

Copyright Accelerating Success 2018

Place a weather symbol in the box.  Then place the type of clothes that you would wear.

| Weather Symbol | Clothing |
| --- | --- |

Copyright Accelerating Success 2018

Activity

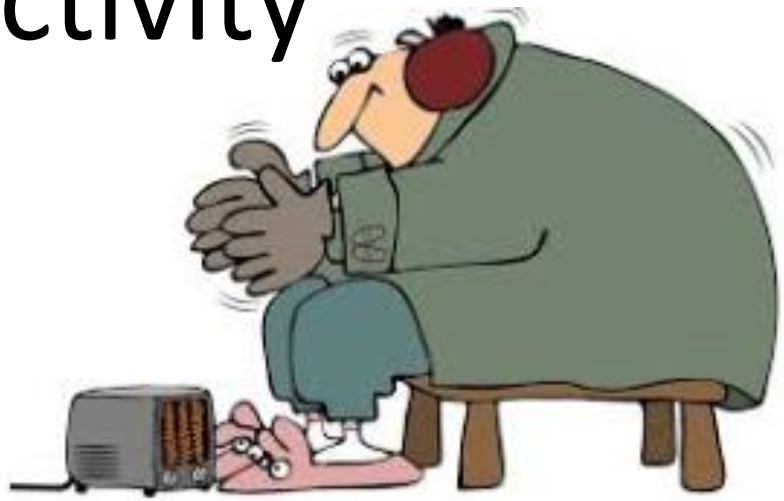

Activity

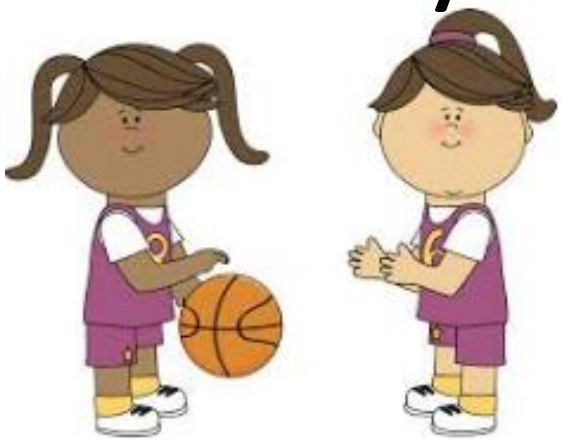

Activity

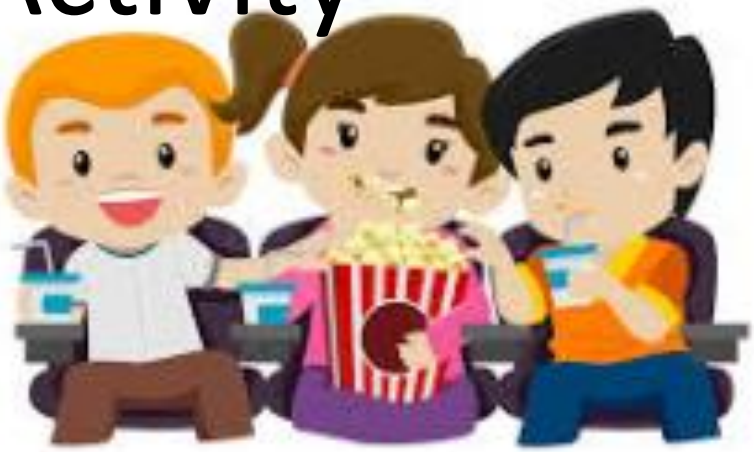

Activity

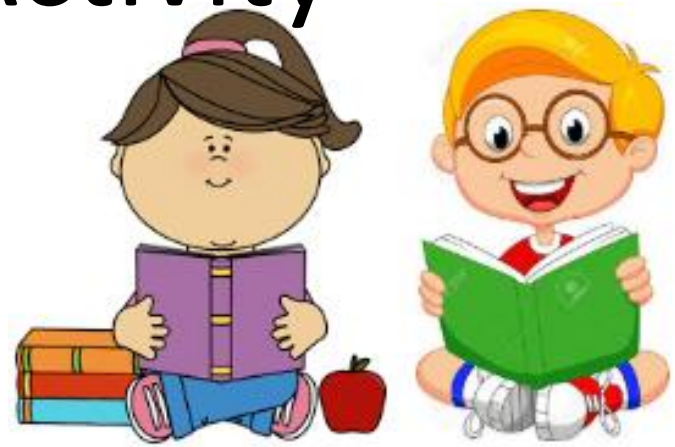

Copyright Accelerating Success 2018

Transportation

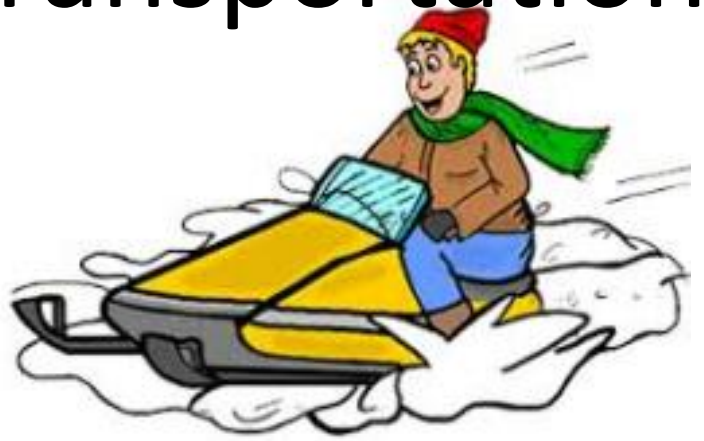

Transportation

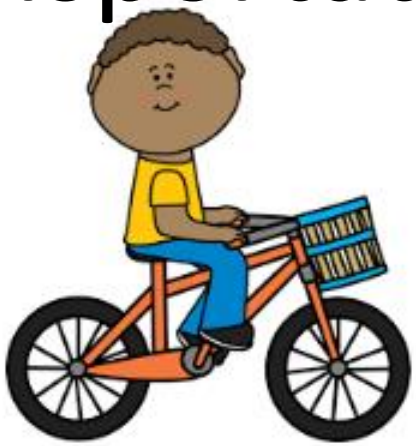

Transportation

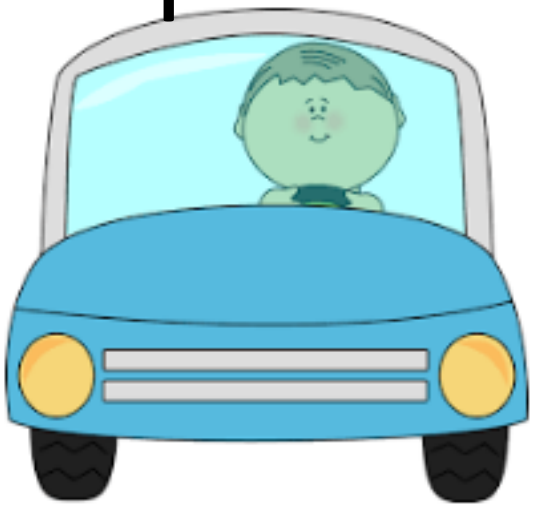

Transportation

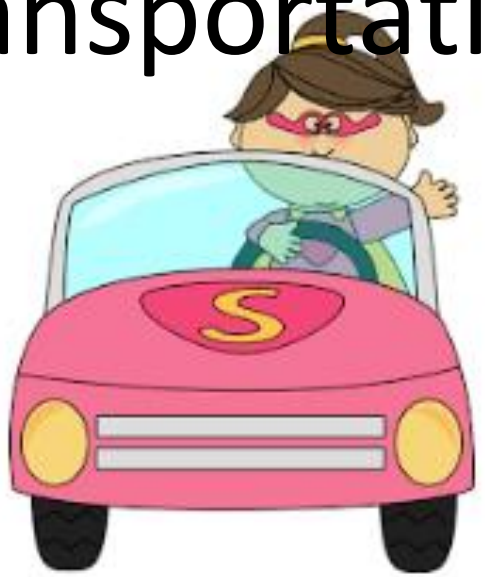


Copyright Accelerating Success 2018

Place a weather symbol in the box. Then place the type of activity that you would do.

| Weather Symbol | Activity |
| --- | --- |

Copyright Accelerating Success 2018

Record the Weather for 15 days.

| High | Low | High | Low | High | Low | High | Low | High | Low | High | Low |
|---|---|---|---|---|---|---|---|---|---|---|---|
| Type | Amount | Type | Amount | Type | Amount | Type | Amount | Type | Amount | Type | Amount |
| Date | | Date | | Date | | Date | | Date | | Date | |
| | | | | | | | | | | | |

| High | Low | High | Low | High | Low | High | Low | High | Low | High | Low |
|---|---|---|---|---|---|---|---|---|---|---|---|
| Type | Amount | Type | Amount | Type | Amount | Type | Amount | Type | Amount | Type | Amount |
| Date | | Date | | Date | | Date | | Date | | Date | |
| | | | | | | | | | | | |

| High | Low | High | Low | High | Low | High | Low | High | Low | High | Low |
|---|---|---|---|---|---|---|---|---|---|---|---|
| Type | Amount | Type | Amount | Type | Amount | Type | Amount | Type | Amount | Type | Amount |
| Date | | Date | | Date | | Date | | Date | | Date | |
| | | | | | | | | | | | |

Copyright Accelerating Success 2018

Place a weather symbol in the box. Then place the type of transportation that you would take.

| Weather Symbol | Transportation |
| --- | --- |

Copyright Accelerating Success 2018

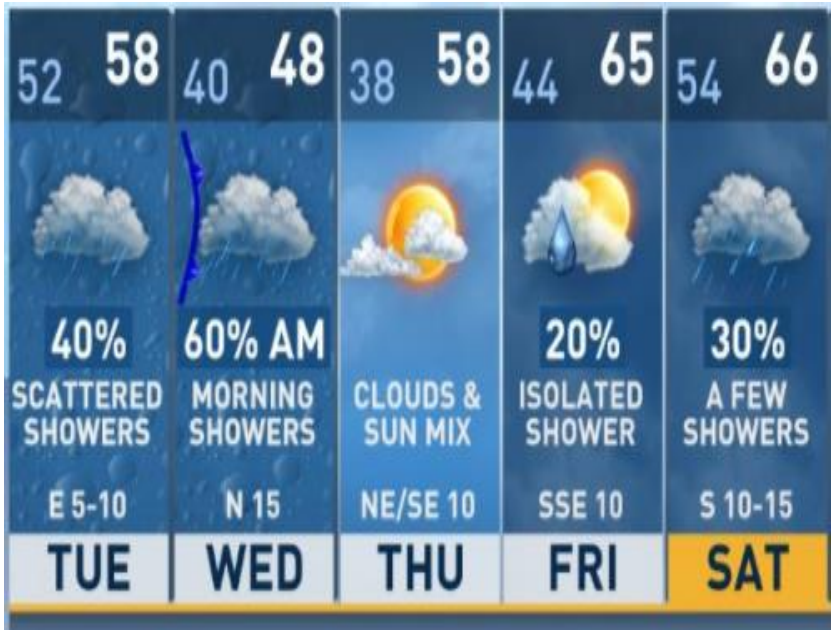


Graph the Precipitation data on the graph.

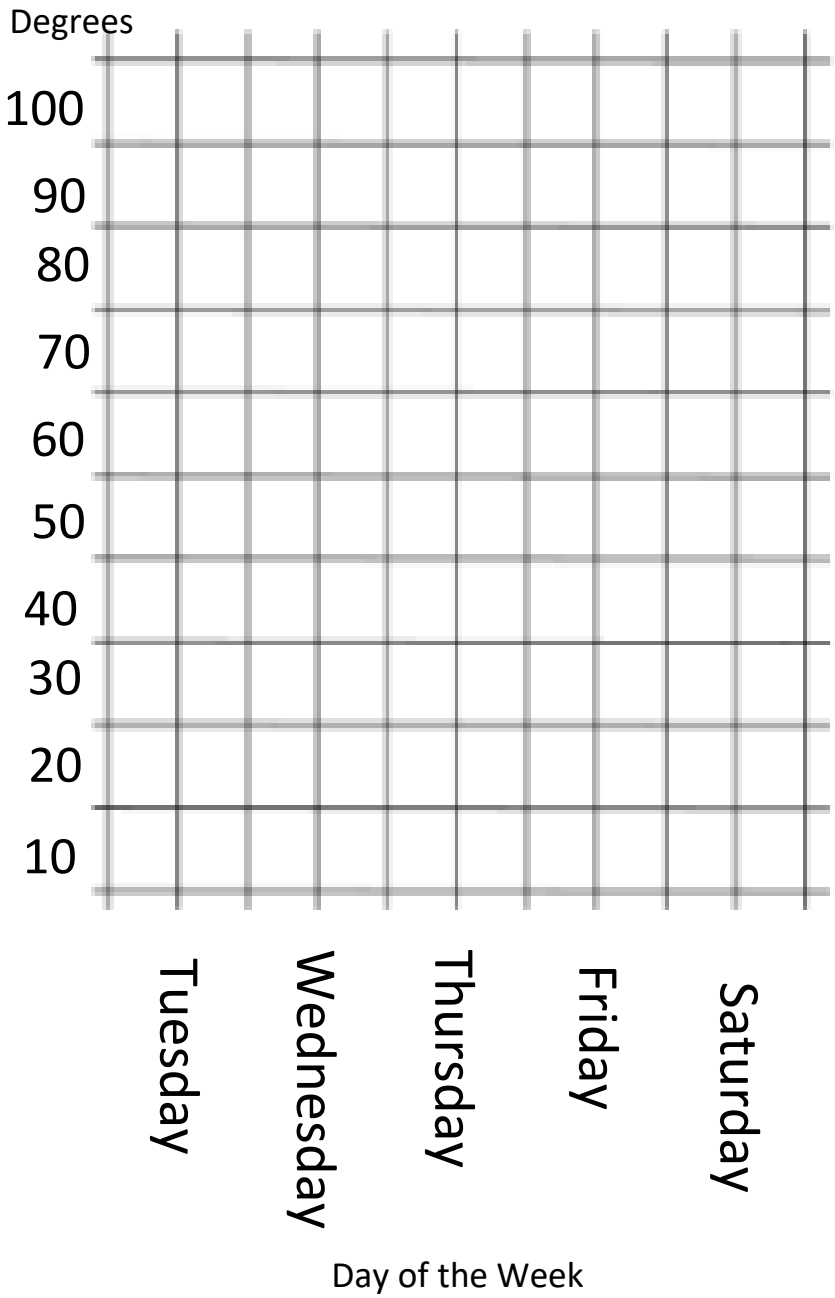


Copyright Accelerating Success 2018

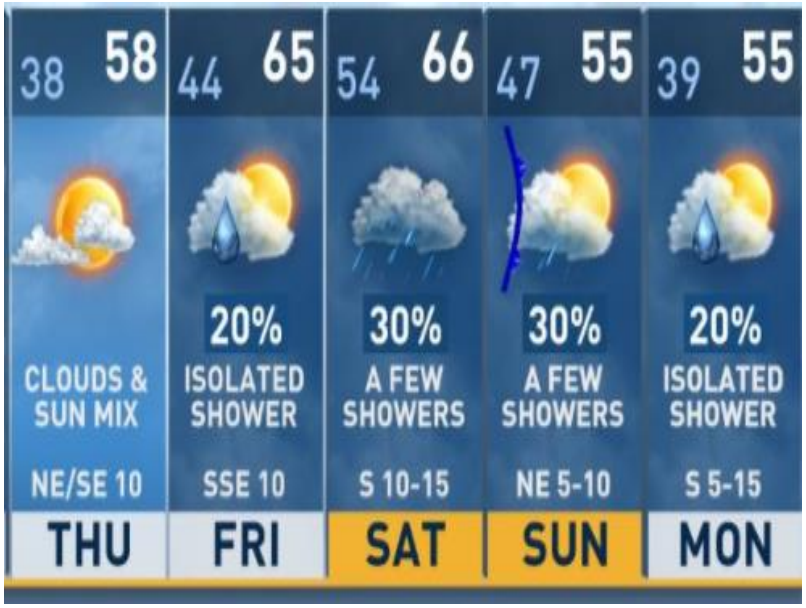


Graph the wind speed data on the graph.

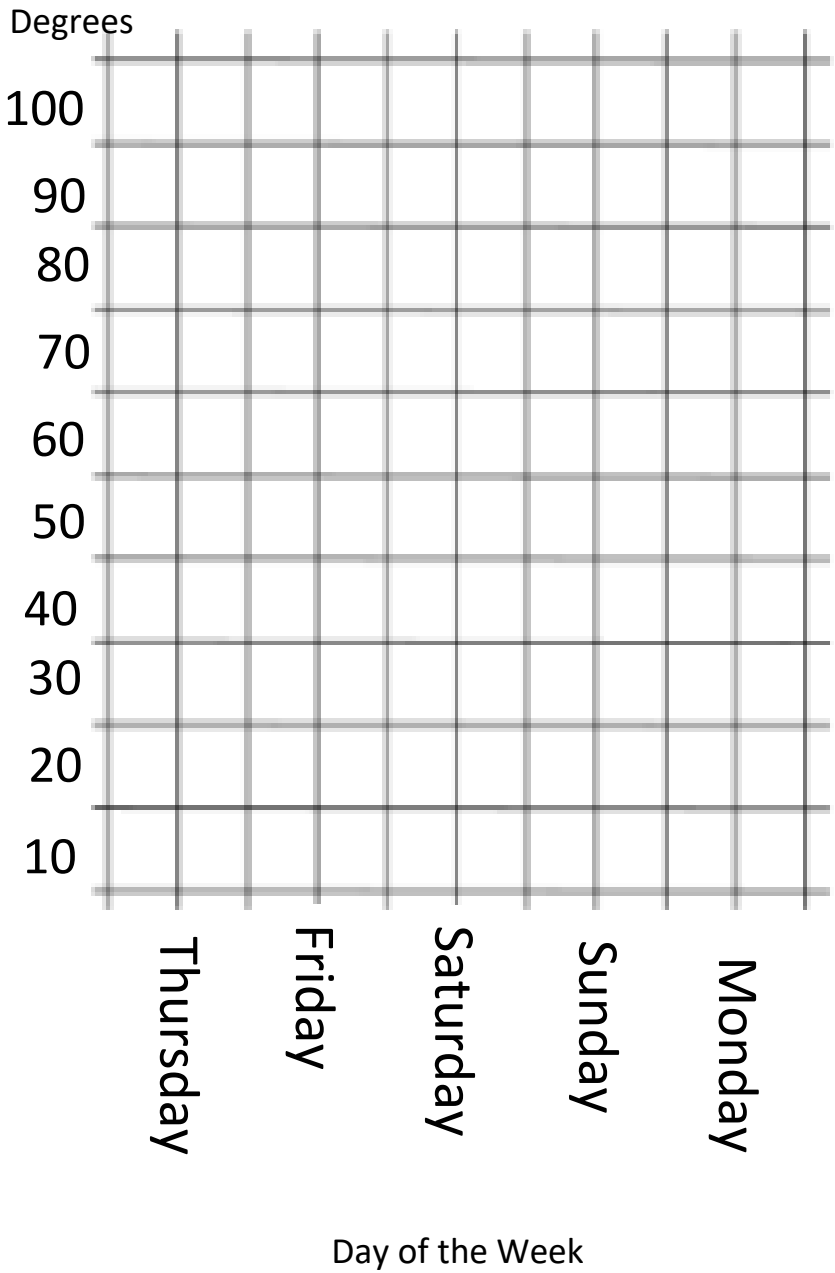


Copyright Accelerating Success 2018

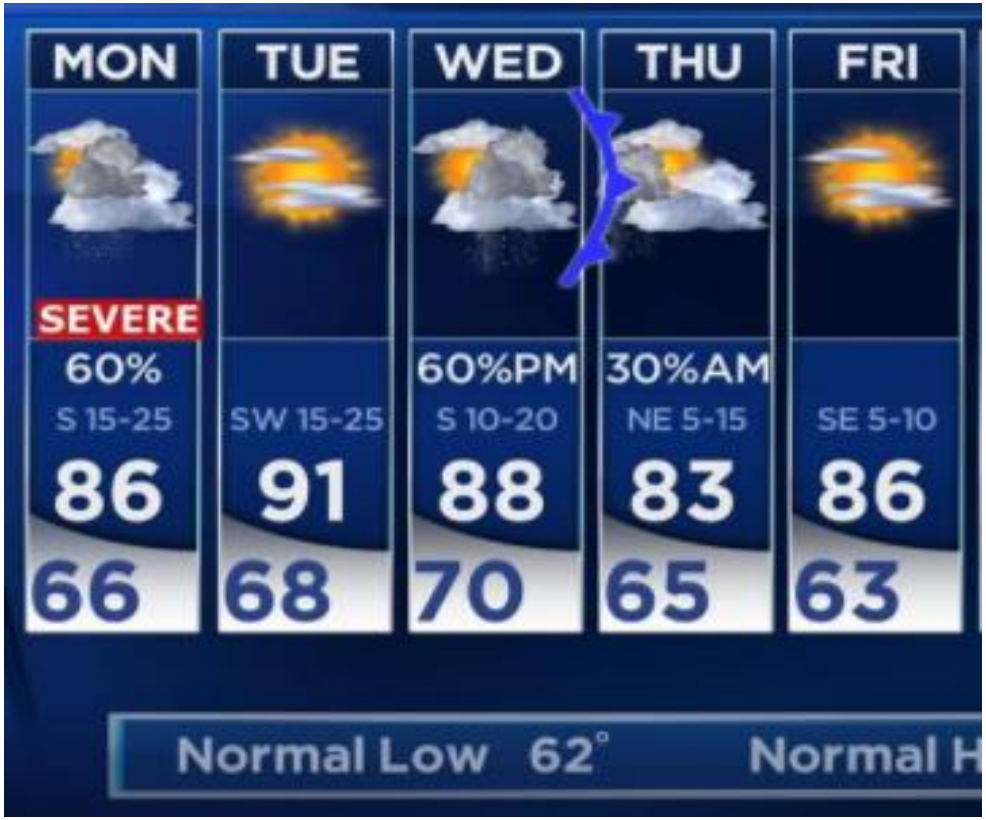


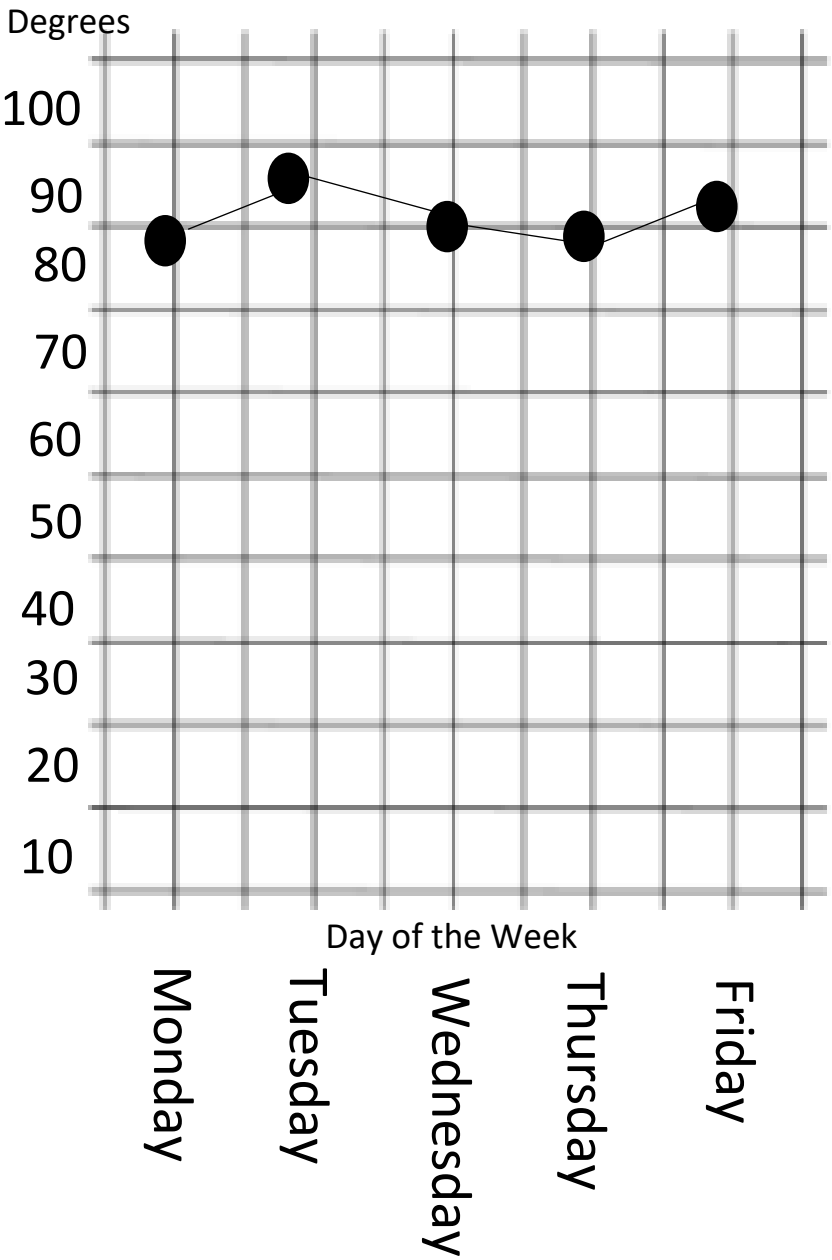


Did you know that we can put weather data in a graph. Look at temperature data.

Copyright Accelerating Success 2018

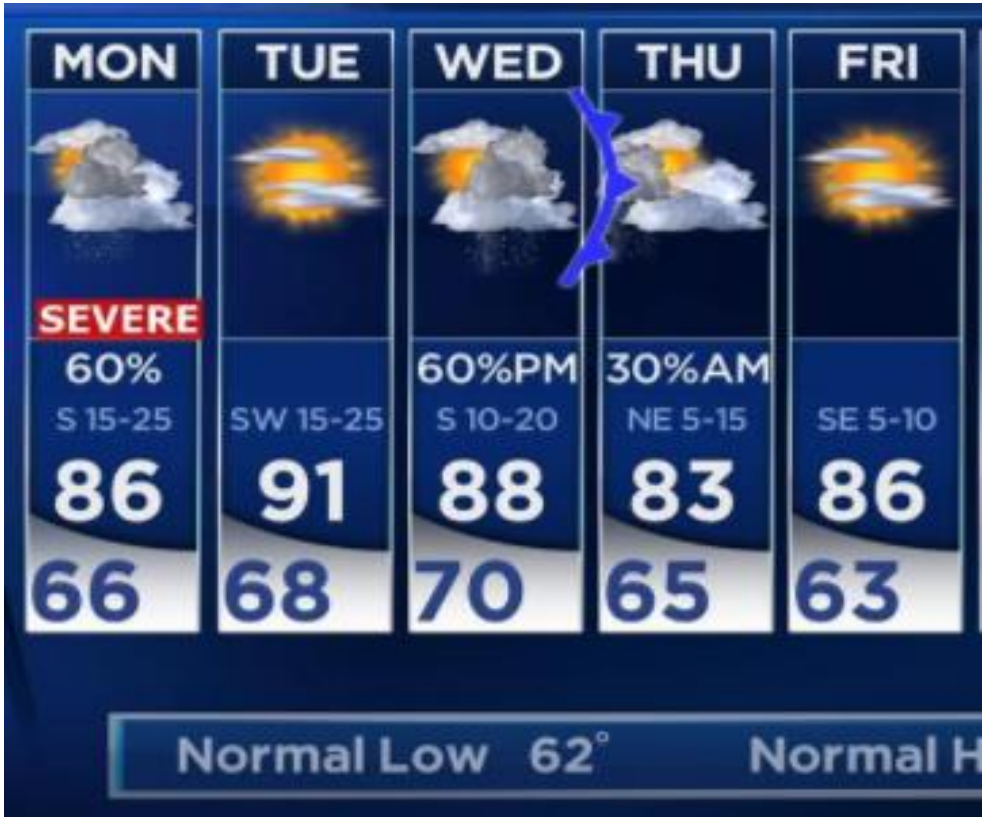


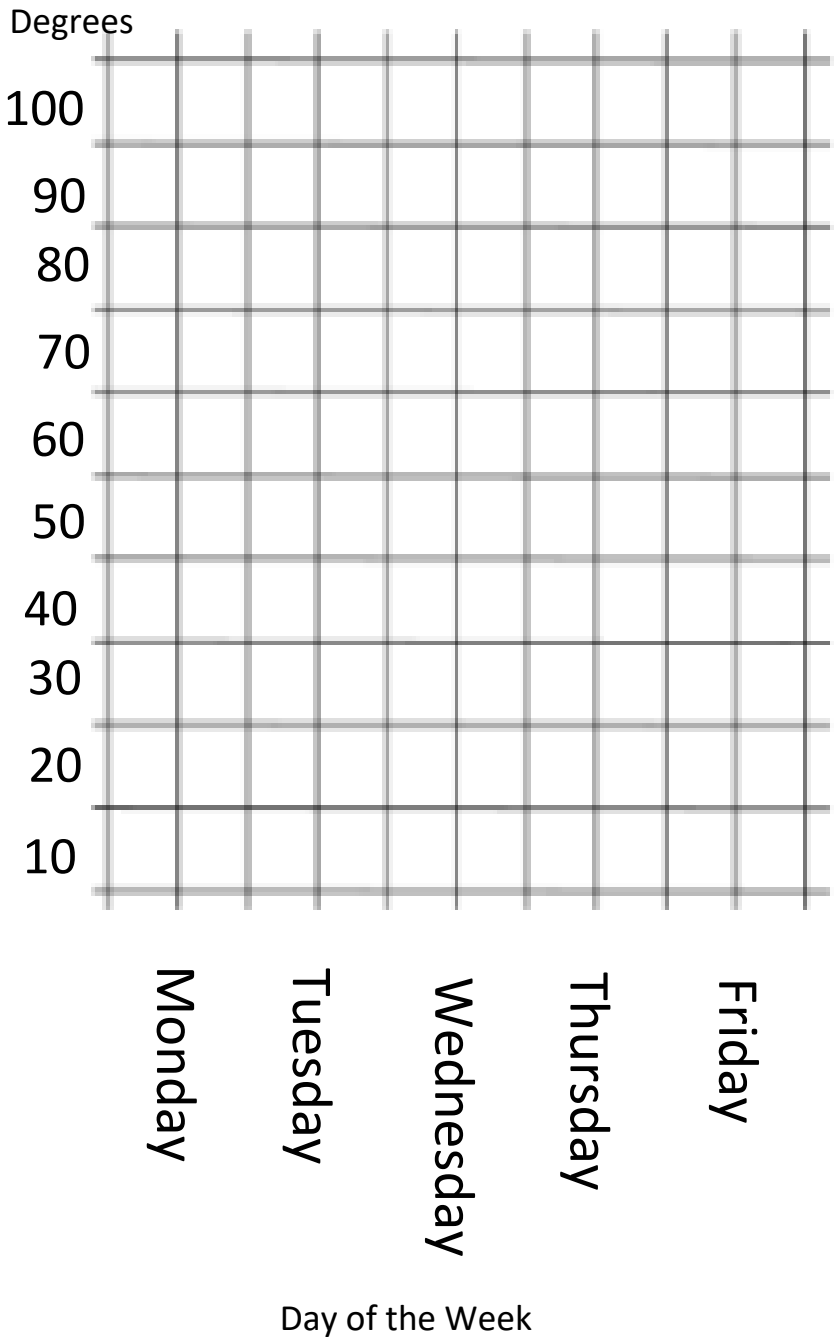


Graph the temperature data on the graph.

Copyright Accelerating Success 2018

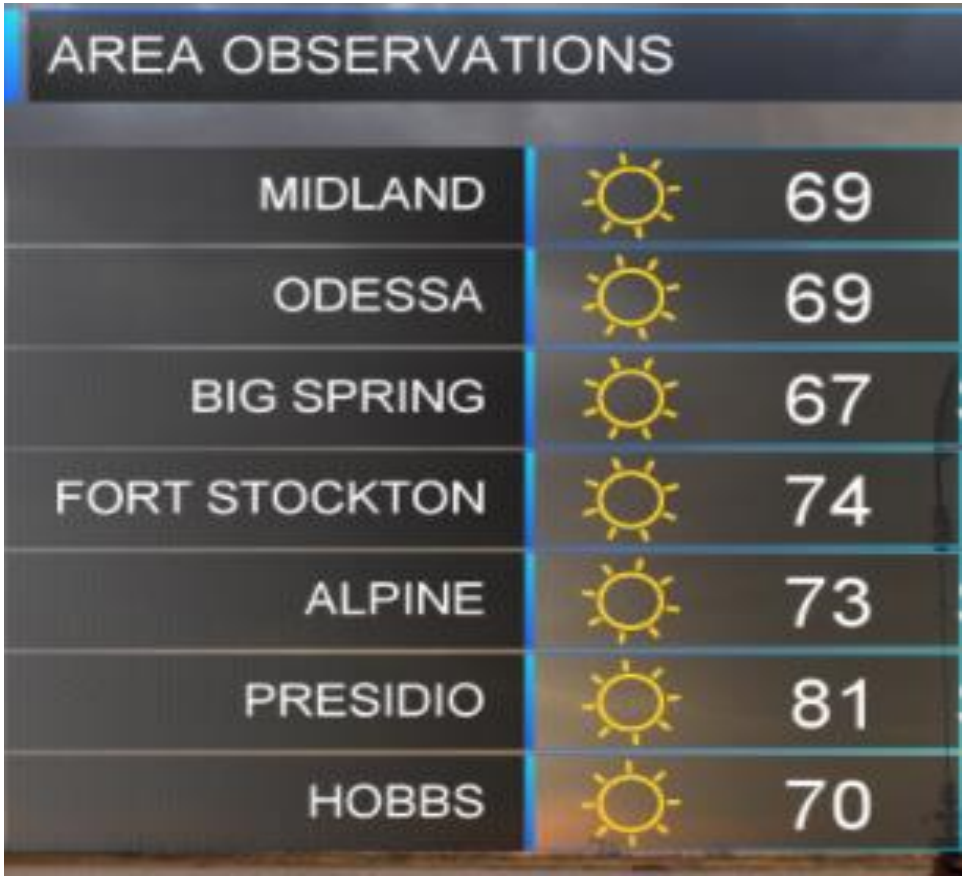


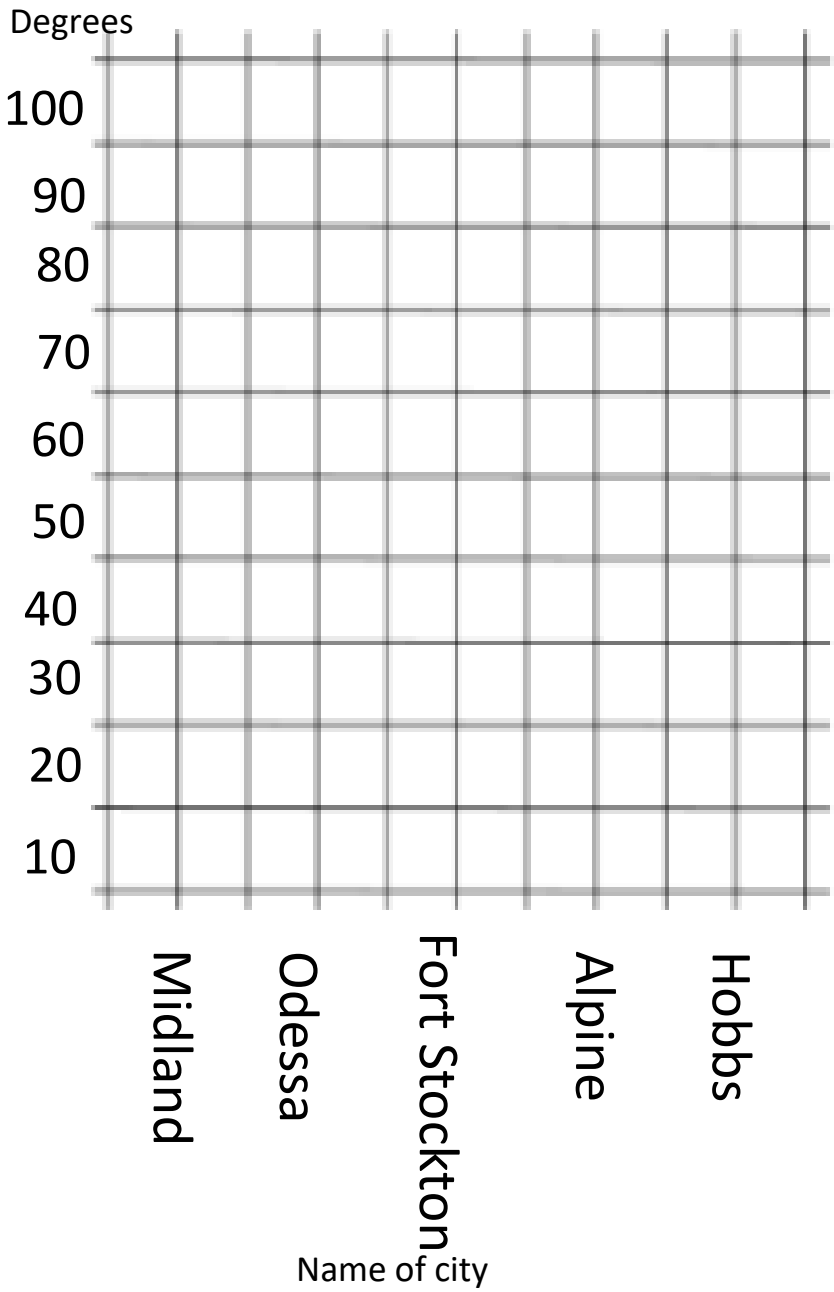


Graph the city temperatures on the graph.

Copyright Accelerating Success 2018

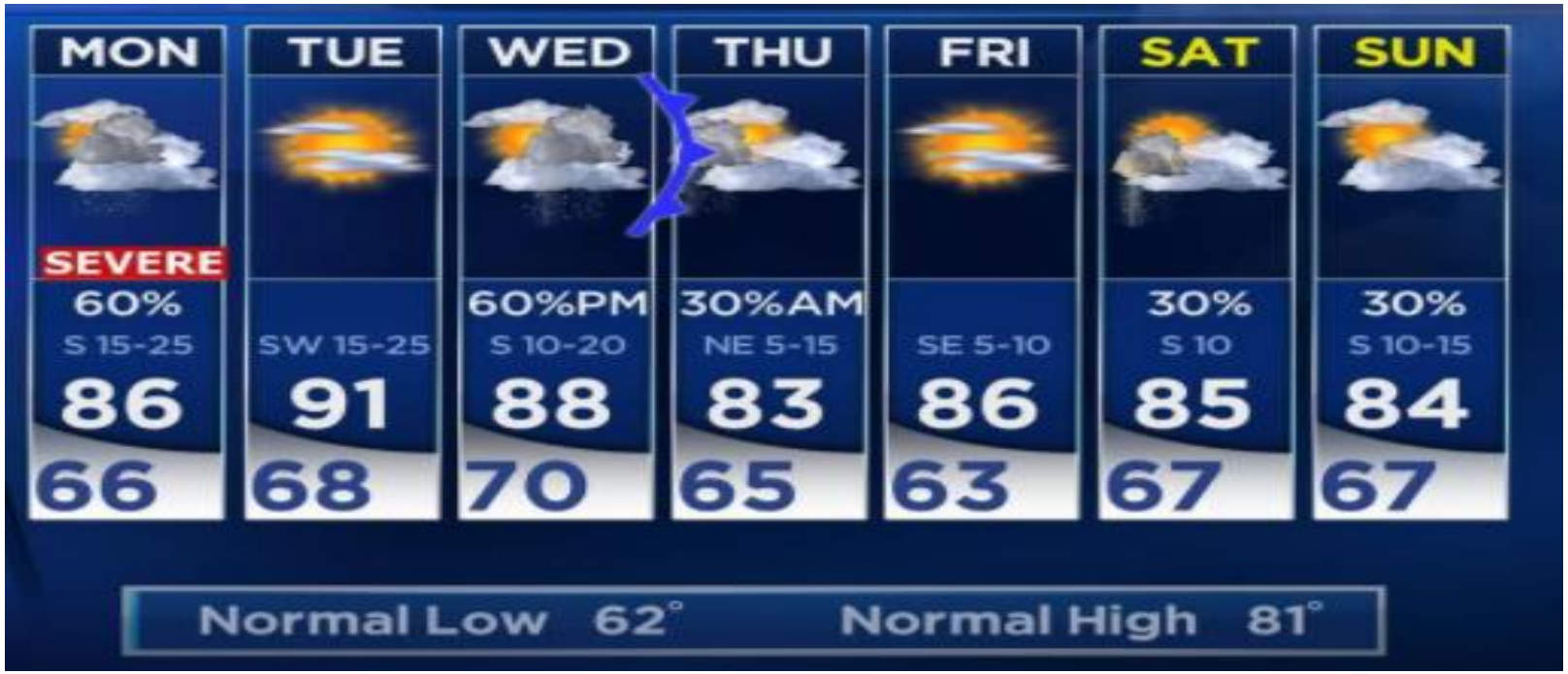


What patterns can you observe in the data above?

_____

_____

_____

_____

Copyright Accelerating Success 2018

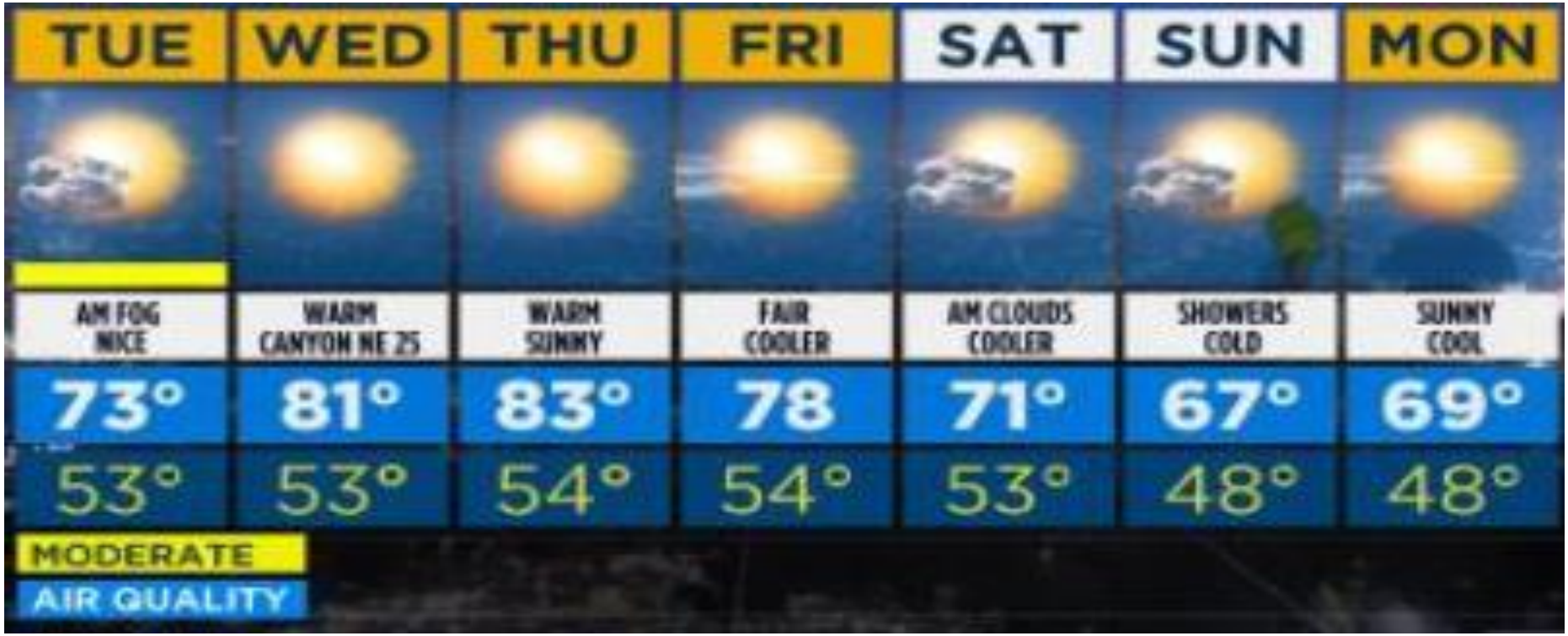


What days will it be cloudy?

_____

_____

_____

Copyright Accelerating Success 2018